Tostan
Dignité pour Tous

Na yiriganden xara

1

baane

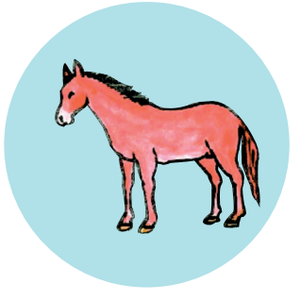

1 + 0 = 1

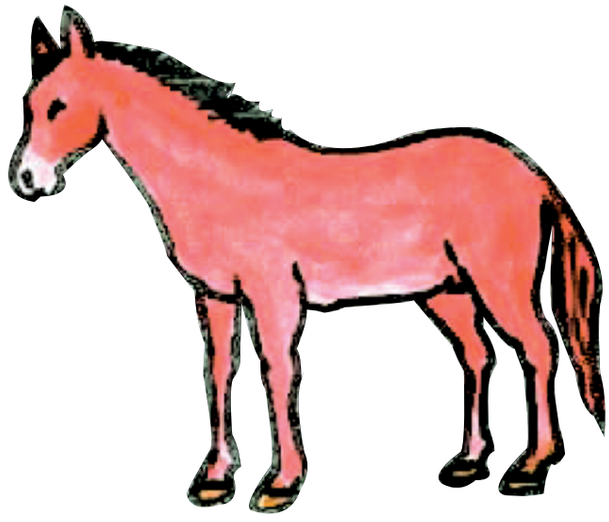

si baane

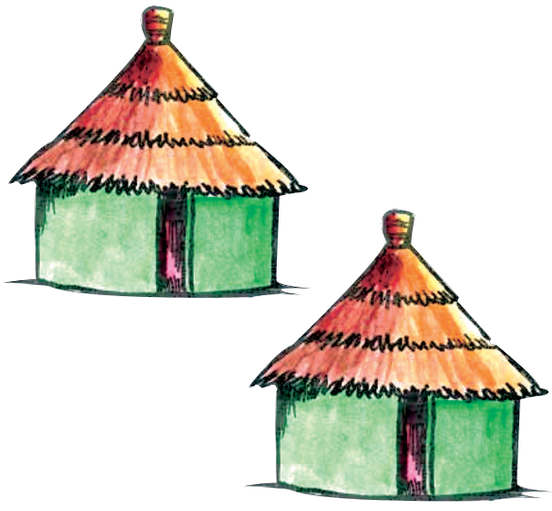

konpo filli

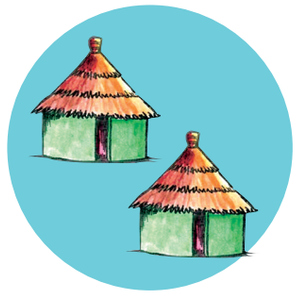

2

fillo

1 + 1 = 2

3

sikko

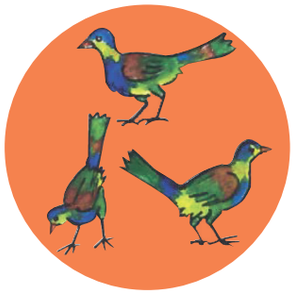

2 + 1 = 3

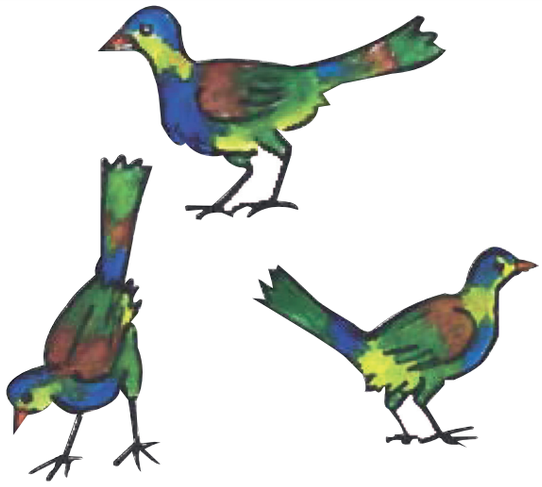

yeliŋu sikki

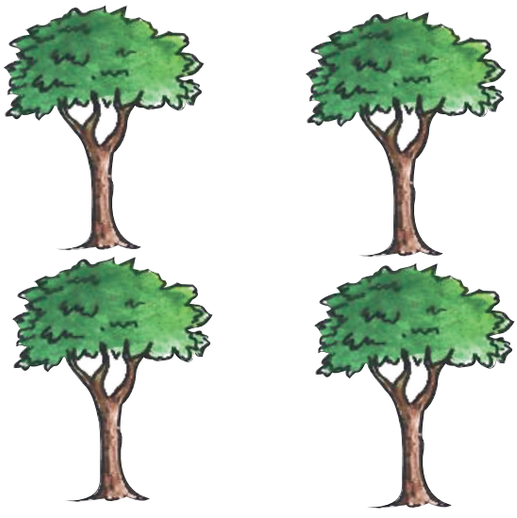

yittu naxati

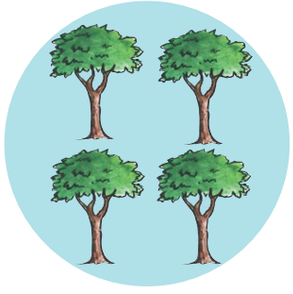

4

naxato

3 + 1 = 4

5

karago

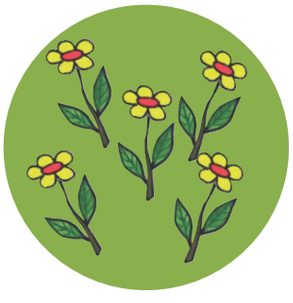

3 + 2 = 5

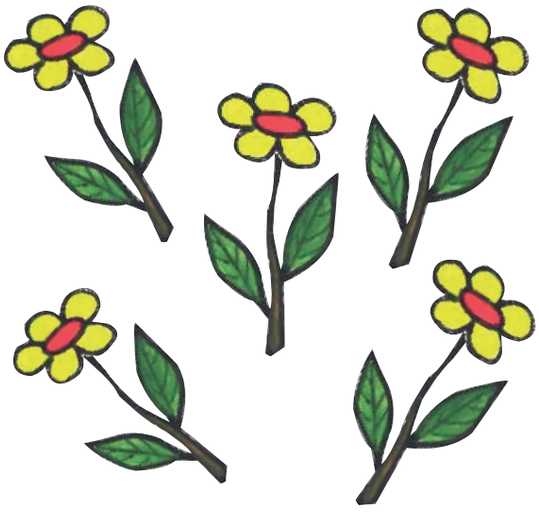

fuugu karagi

6

tummu

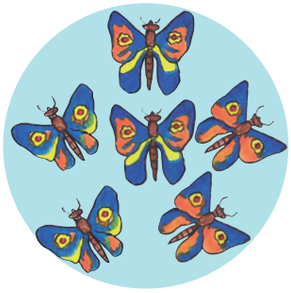

5 + 1 = 6

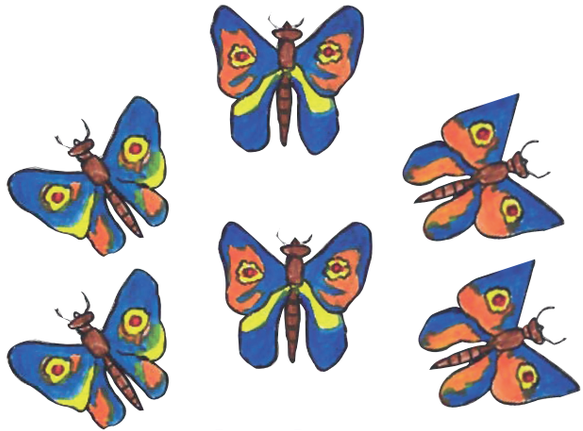

moodinlemmu tummi

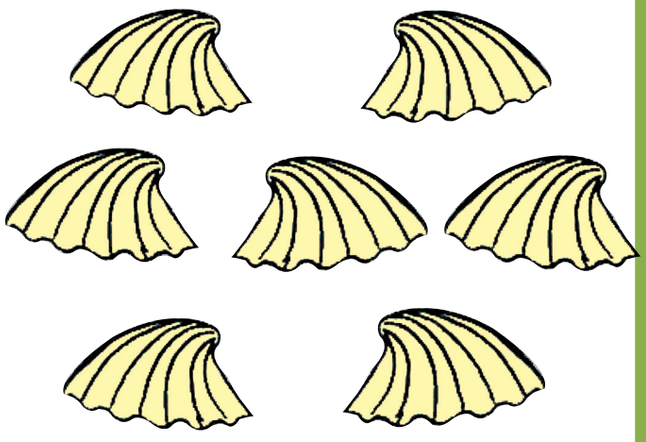

xarafunu ñeri

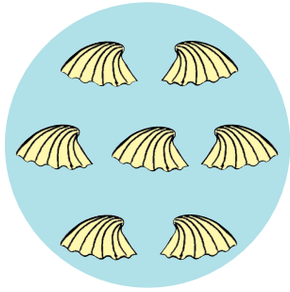

7

ñeru

5 + 2 = 7

8

segu

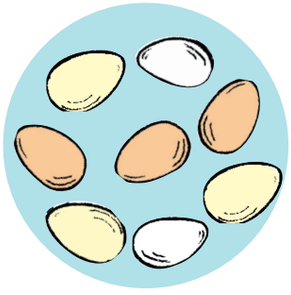

5 + 3 = 8

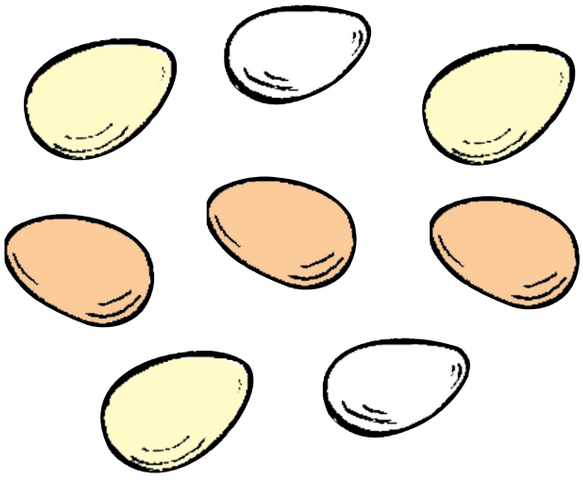

sellinxabaanu segi

9

kabu

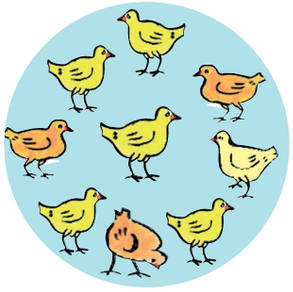

5 + 4 = 9

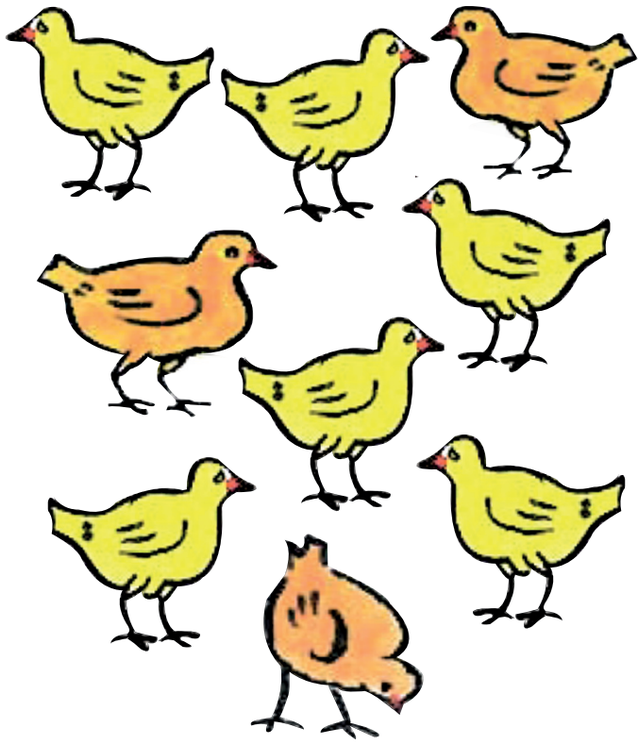

sellinlemmu kabi

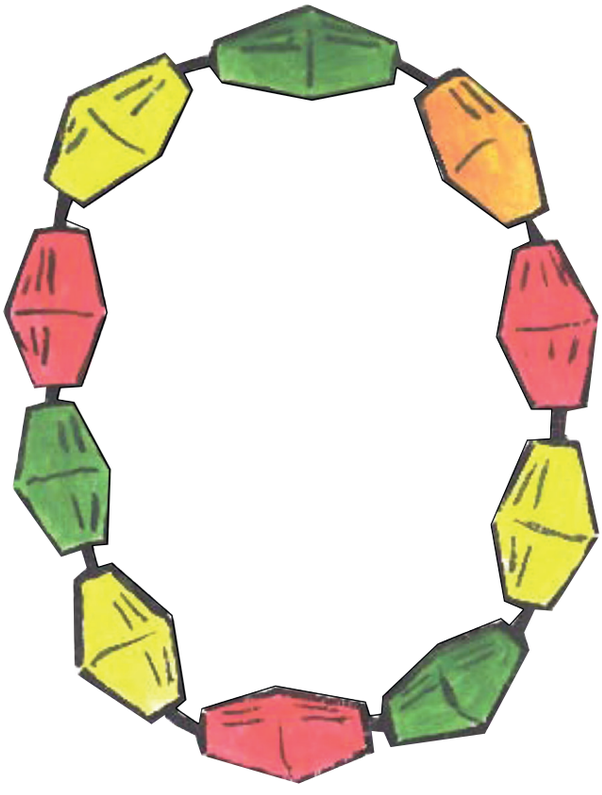

cakka funsu tammi

10

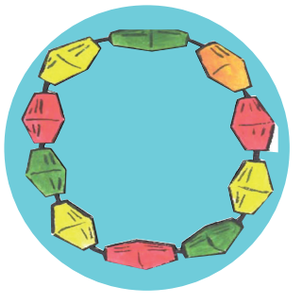

tammu

5 + 5 = 10

This work is licensed under a Creative Commons Attribution Non-Commercial No Derivatives (CC BY-NC-ND) License.